Interpreting Scaled Bar Charts

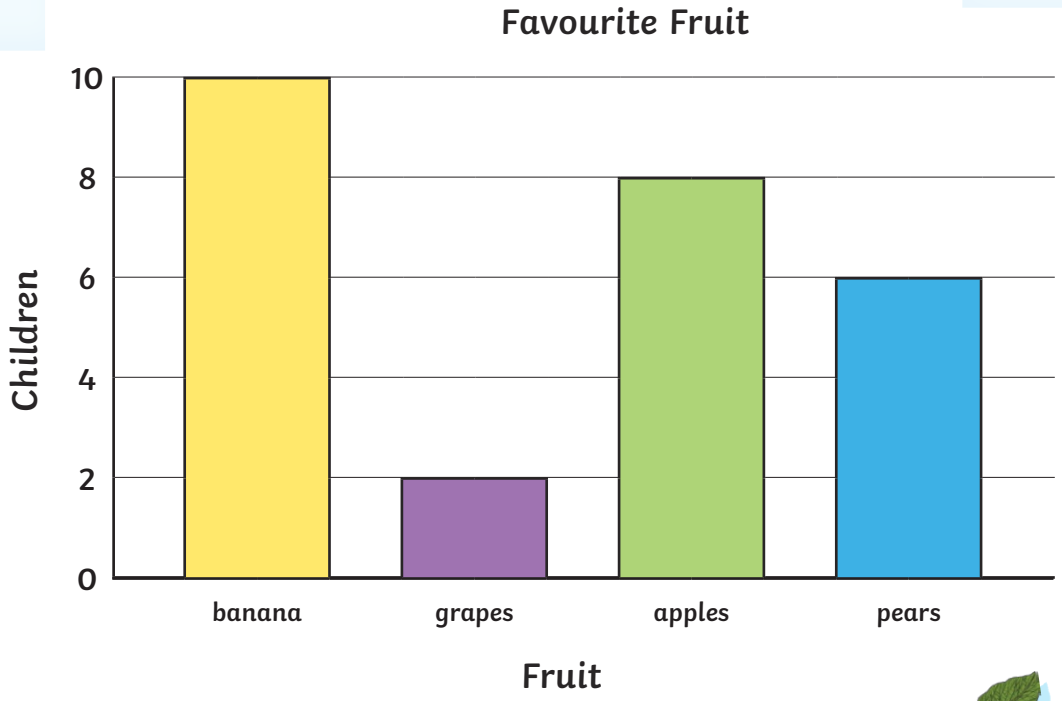

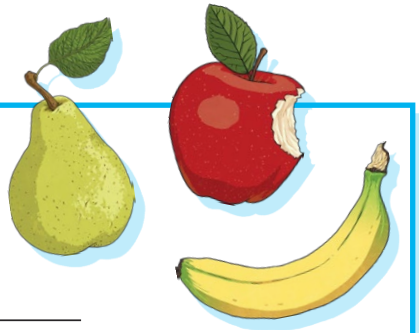

Answer the following questions.

1) What is the favourite fruit? _____

2) How many children chose apples as their favourite fruit? _____

3) How many more children chose bananas than grapes as their favourite fruit? _____

4) How many children in total chose apples or pears as their favourite fruit? _____

Write your own questions for a friend.

_____

_____

_____

_____

_____

_____

visit twinkl.com

Interpreting Scaled Bar Charts

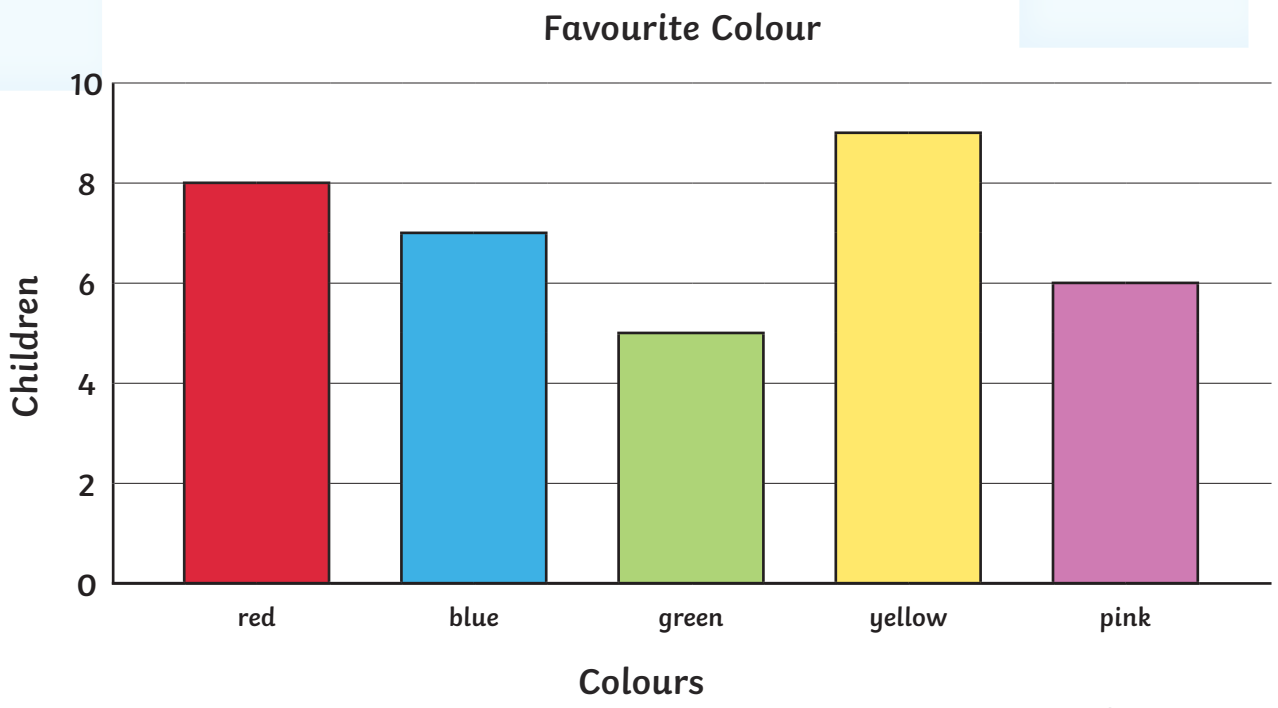

Answer the following questions.

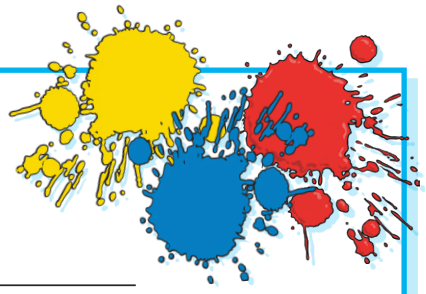

1) What is the least favourite colour? _____

2) How many children chose yellow as their favourite colour? _____

3) How many fewer children chose green than blue as their favourite colour? _____

4) How many children in total chose pink or red as their favourite colour? _____

Write your own questions for a friend.

_____

_____

_____

_____

_____

_____

visit twinkl.com

Interpreting Scaled Bar Charts

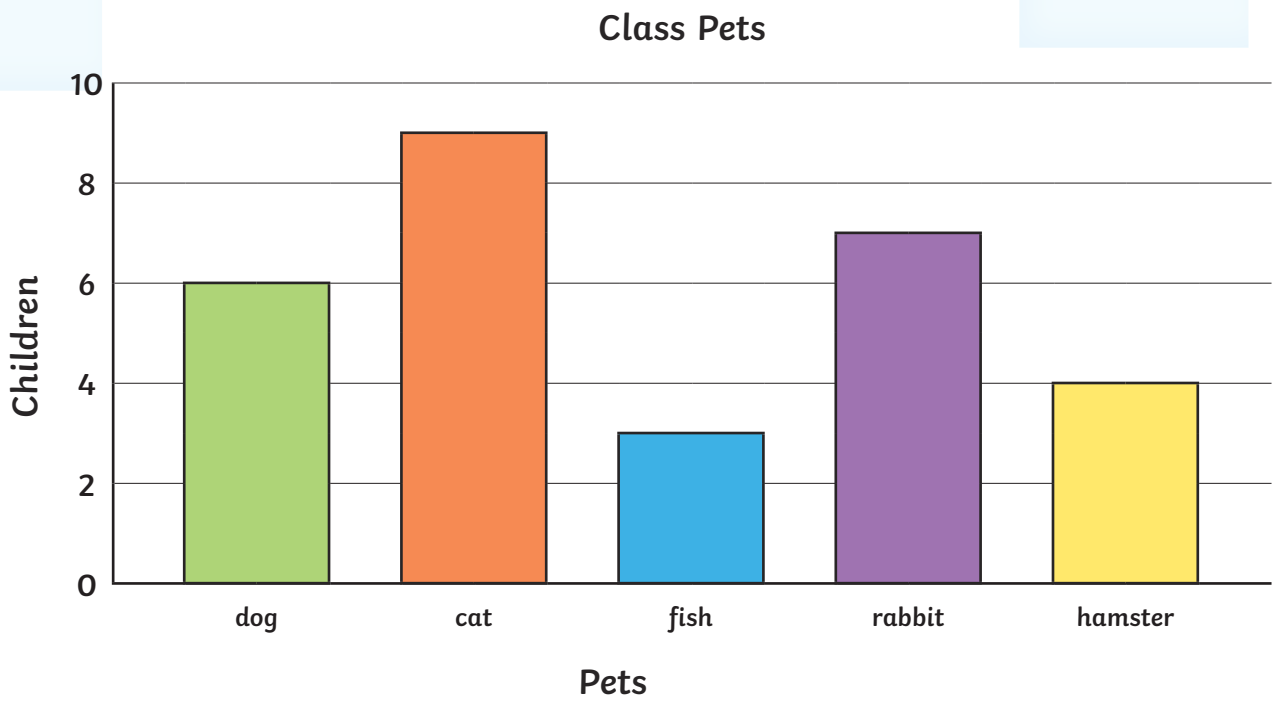

Answer the following questions.

1) What is the most common pet? _____

2) How many pets are there in the class? _____

3) How many more rabbits than hamsters are there? _____

4)

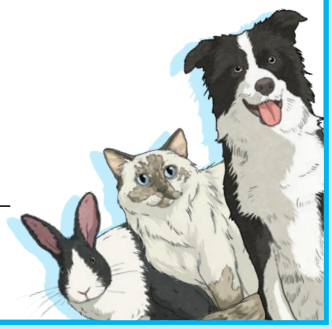

How many fewer dogs than cats are there? _____

Write your own questions for a friend.

_____

_____

_____

_____

_____

_____

visit twinkl.com

Interpreting Scaled Bar Charts **Answers**

Favourite Fruit

1) What is the favourite fruit? **banana**

2) How many children chose apples as their favourite fruit? **8**

3) How many more children chose bananas than grapes as their favourite fruit? **8**

4) How many children in total chose apples or pears as their favourite fruit? **14**

Favourite Colour

1) What is the least favourite colour? **green**

2) How many children chose yellow as their favourite colour? **9**

3) How many fewer children chose green than blue as their favourite colour? **2**

4) How many children in total chose pink or red as their favourite colour? **14**

Class Pets

1) What is the most common pet? **cat**

2) How many pets are there in the class? **29**

3) How many more rabbits than hamsters are there? **3**

4) How many fewer dogs than cats are there? **3**