Name Date

IDENTIFY 3D SHAPES SHEET 3

Write down the name of each of the 3d shapes below.

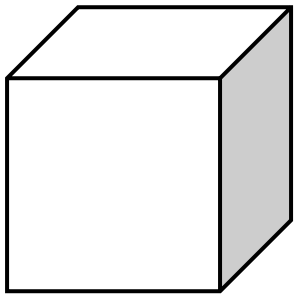	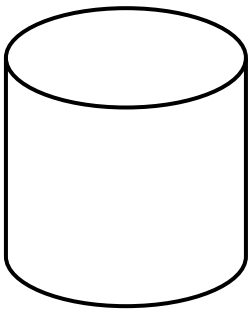	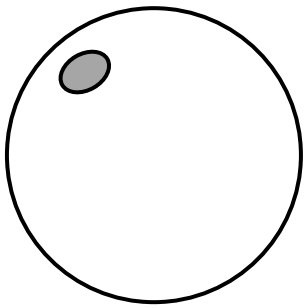
Name of shape	Name of shape	Name of shape
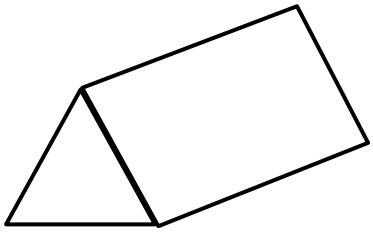	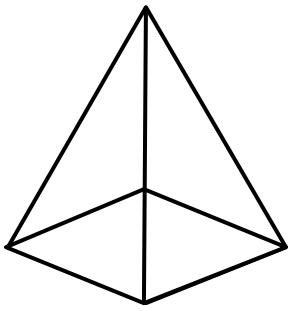	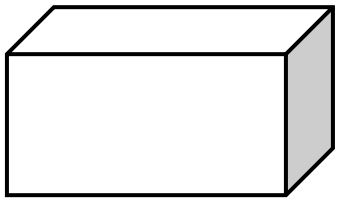
Name of shape	Name of shape	Name of shape

Cuboid	Triangular prism	Cylinder
Square based pyramid	Cube	Sphere

Free Math Sheets, Math Games and Math Help
MATH-SALAMANDERS.COM

Name Date

IDENTIFY 3D SHAPES SHEET 3 ANSWERS

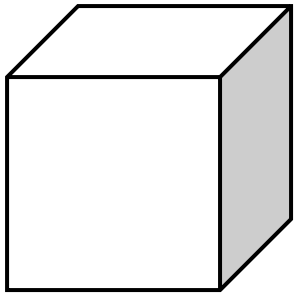	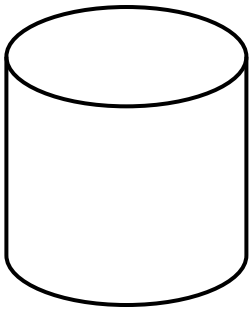	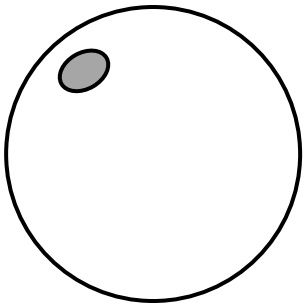
Cube	Cylinder	Sphere
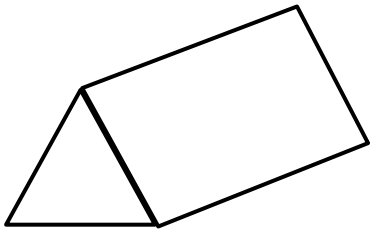	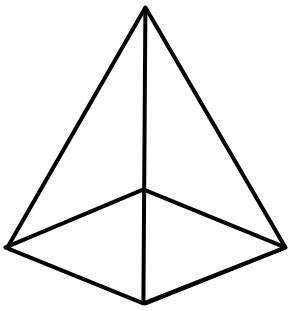	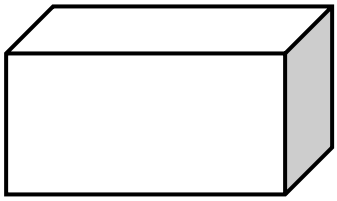
Triangular prism	Square based pyramid	Cuboid