# Drawing Circuit Diagrams

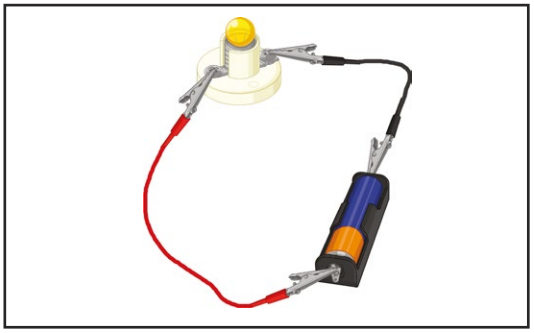

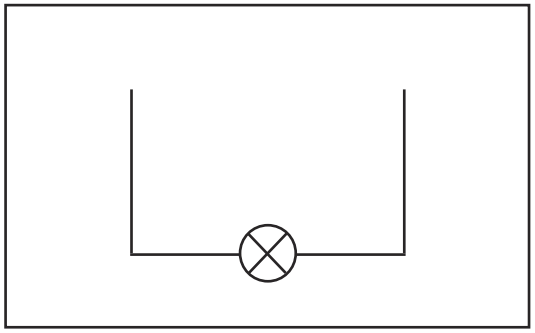

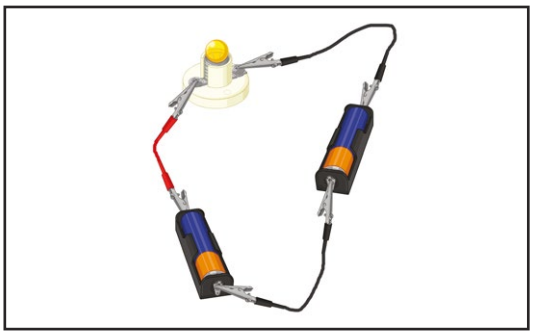

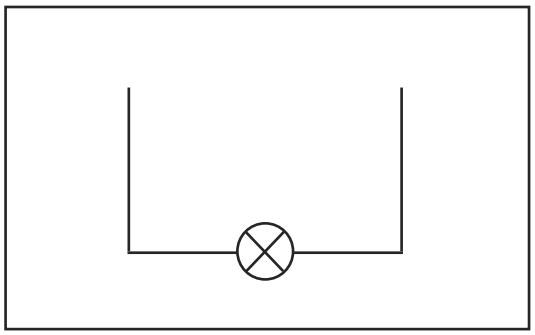

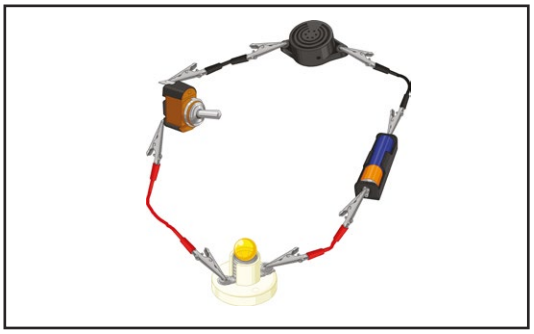

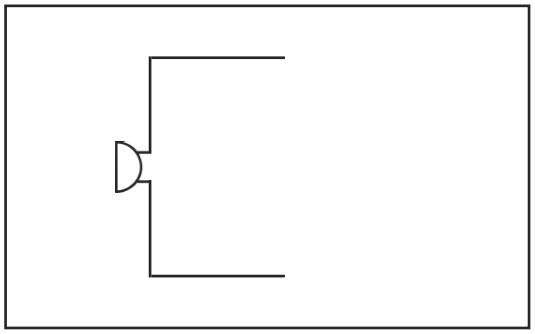

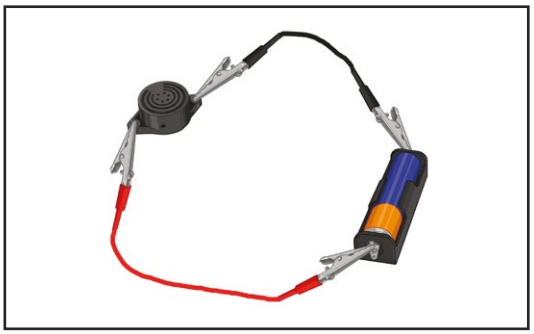

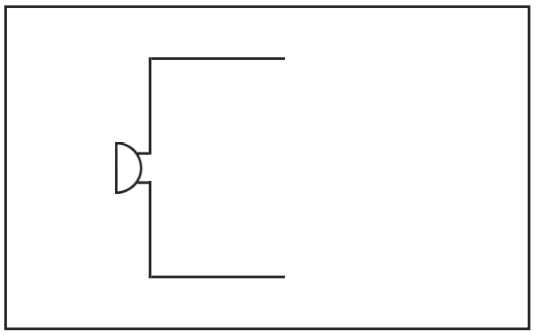

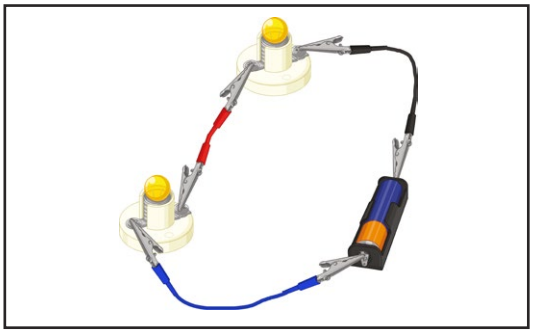

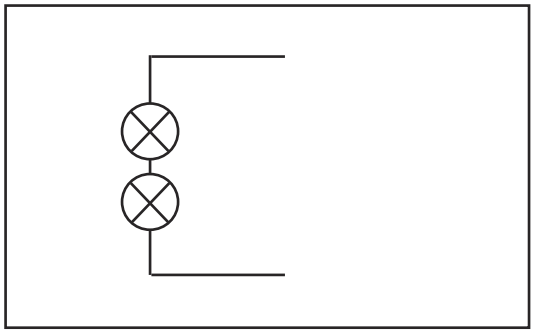

For each of the five pictures below, complete the corresponding circuit diagram using symbols.
**Remember to use a pencil and ruler.**

# Drawing Circuit Diagrams Answers

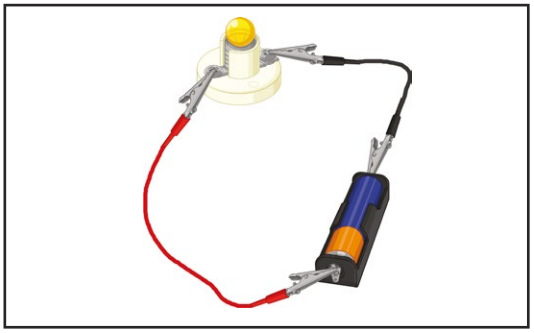

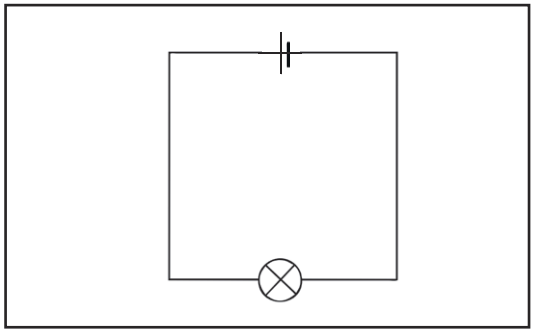

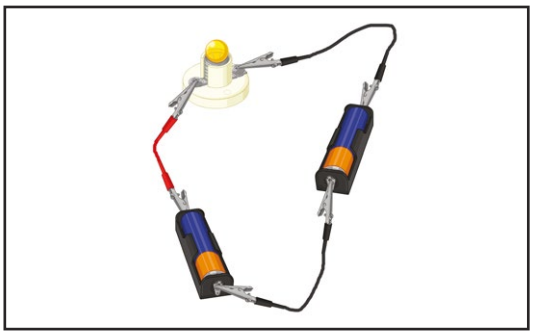

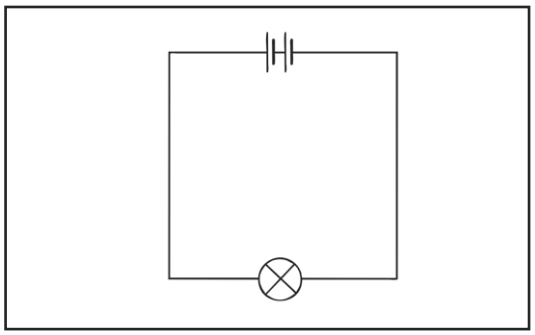

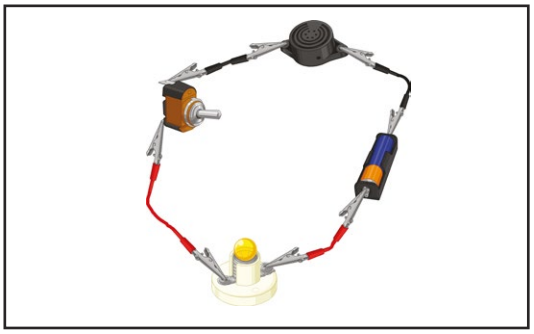

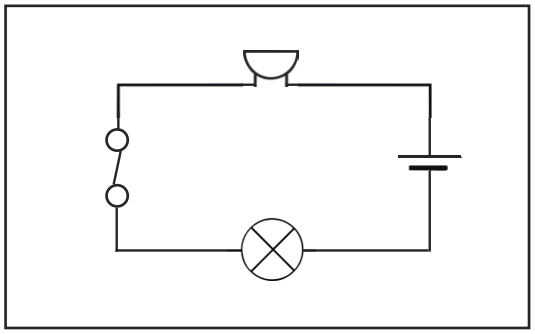

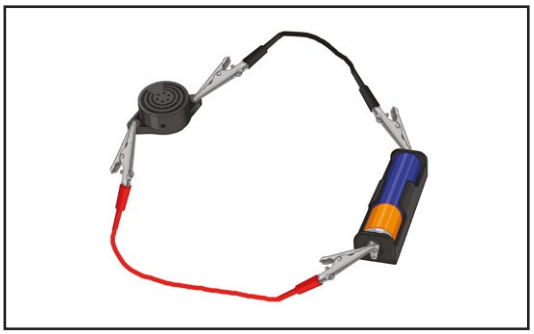

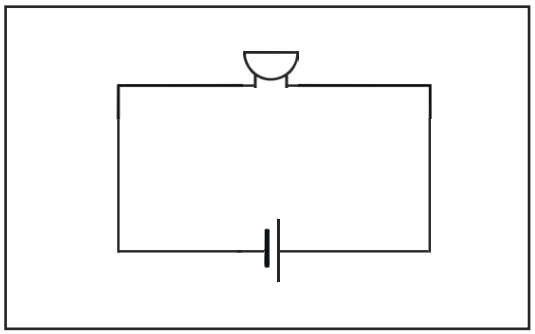

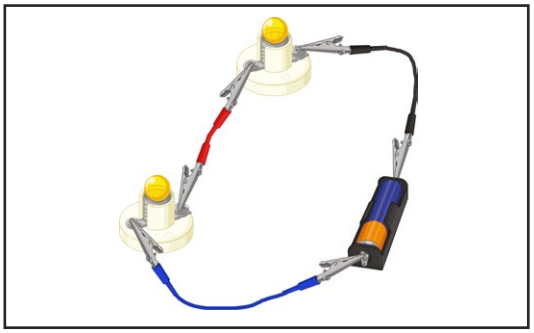

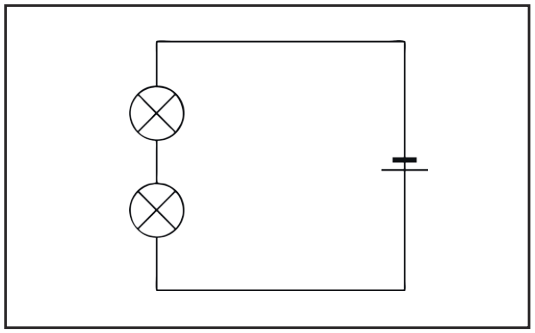

For each of the five pictures below, complete the corresponding circuit diagram using symbols.
**Remember to use a pencil and ruler.**