Corbett maths

Angles

Videos 30, 34, 35, 39 on Corbettmaths

Examples

Workout

Click here

Scan here

Question 1: Calculate the size of the missing angles

(a)

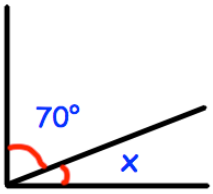

(b)

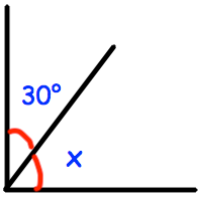

(c)

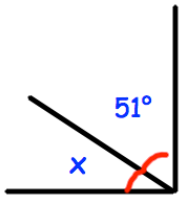

(d)

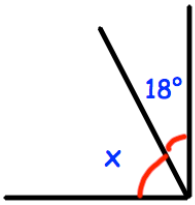

(e)

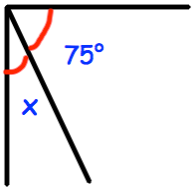

(f)

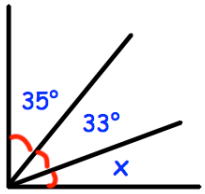

(g)

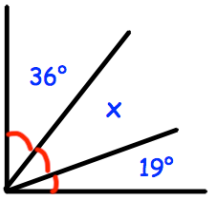

(h)

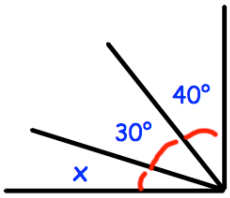

(i)

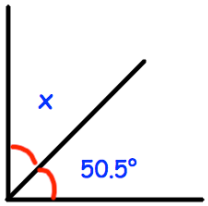

Question 2: Calculate the size of the missing angles

(a)

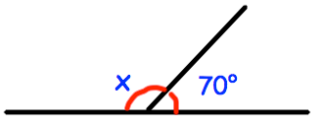

(b)

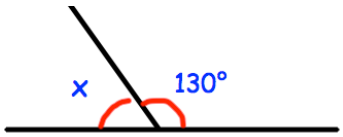

(c)

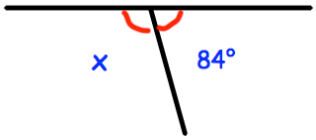

(d)

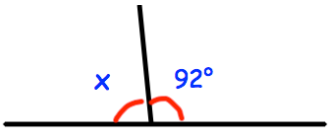

(e)

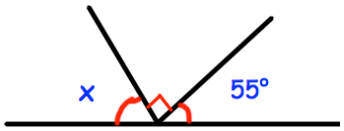

(f)

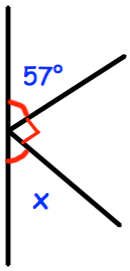

© CORBETTMATHS 2016

Angles

Videos 30, 34, 35, 39 on Corbettmaths

(g)

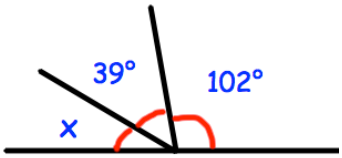

(h)

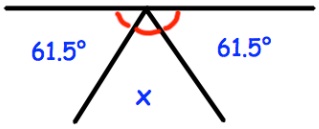

(i)

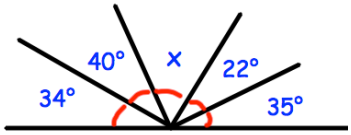

Question 3: Calculate the size of the missing angles

(a)

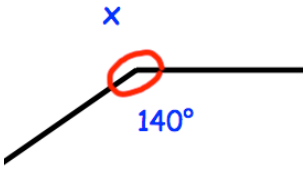

(b)

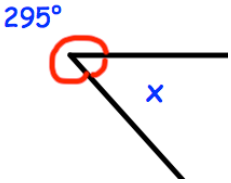

(c)

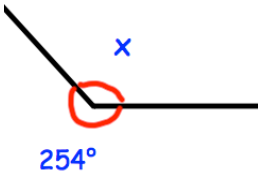

(d)

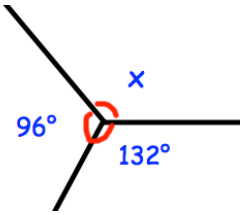

(e)

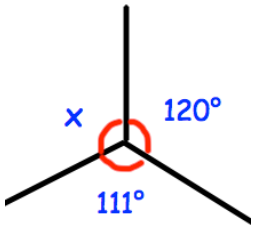

(f)

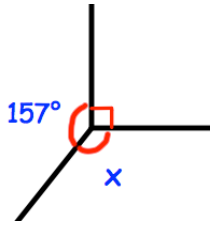

(g)

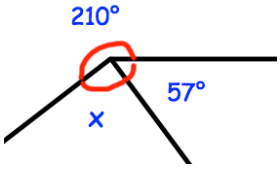

(h)

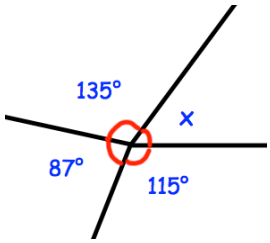

(i)

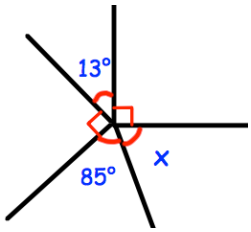

Question 4: Shown below are two straight lines that cross.
Calculate the size of the missing angles

(a)

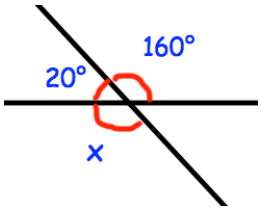

(b)

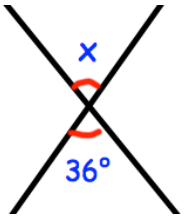

(c)

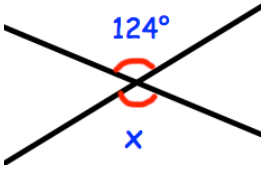

(d)

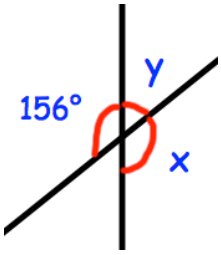

(e)

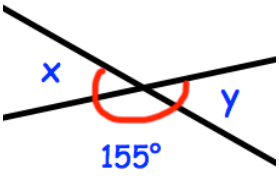

(f)

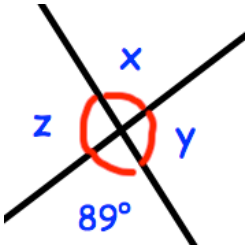

© CORBETTMATHS 2016

Corbett maths

Angles

Videos 30, 34, 35, 39 on Corbettmaths

Question 5: Calculate the size of the missing angles

(a)

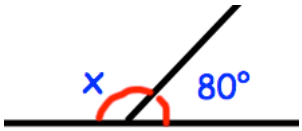

(b)

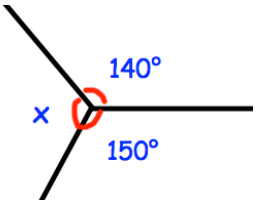

(c)

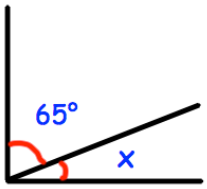

(d)

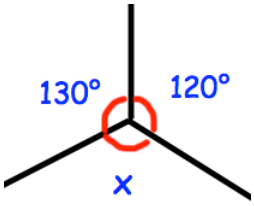

(e)

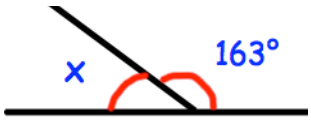

(f)

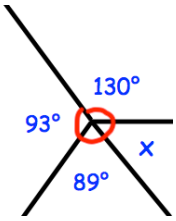

(g)

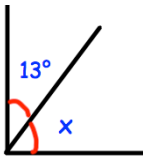

(h)

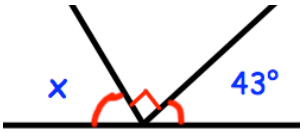

(i)

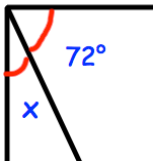

(j)

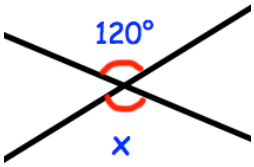

(k)

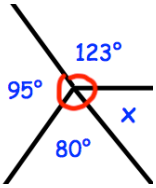

(l)

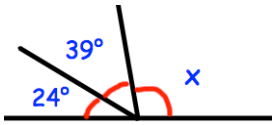

(m)

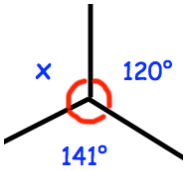

(n)

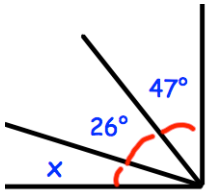

(o)

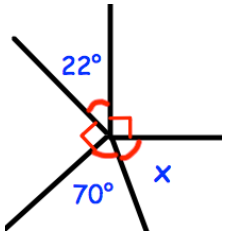

(p)

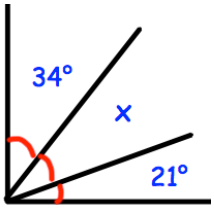

(q)

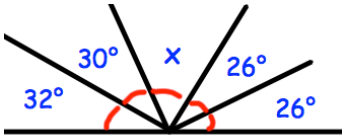

(r)

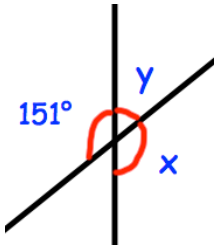

Answers

Click here

Scan here

© CORBETTMATHS 2016