Area of a triangle

WALT - Understand triangle area rules by working on a practical investigation and use the triangle area rules to solve area problems in a composite area problem
Success Criteria: I understand that a triangle can be ½ of a rectangle. I can divide a shape into triangular parts to calculate the area

Try a practical investigation

Investigation 2 Area of a triangle

Follow the steps to develop a rule for finding the area of a triangle.

1 *Step 1*: Find the area of each rectangle.

a

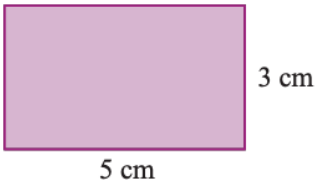

b

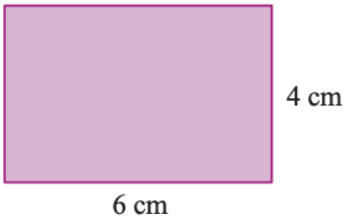

Step 2: Find the shaded area within each rectangle.

a

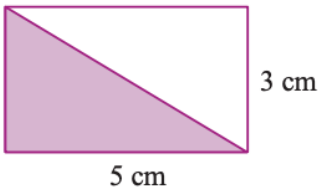

b

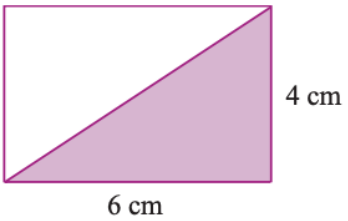

Step 3: Find the area of each shaded triangle.

a

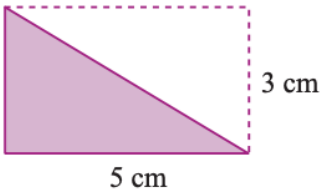

b

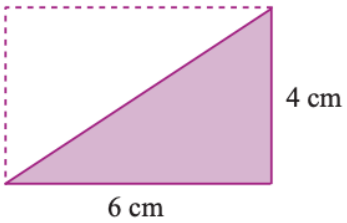

2 *Step 1*: Find the area of each rectangle.

a

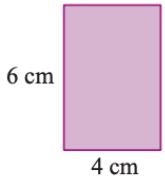

b

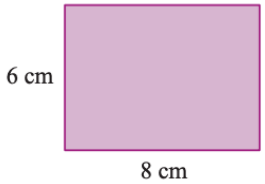

Step 2: Find the area of each shaded triangle.

a

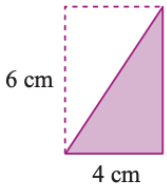

b

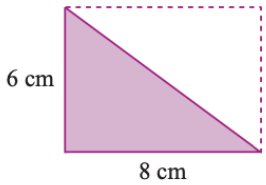

3

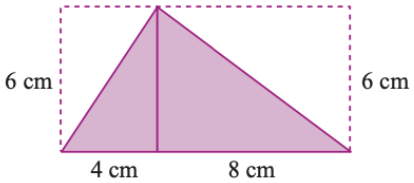

The rectangles in question **2** can be put together as shown. What is the area of the shaded triangle formed?

4 Find the area of each shaded triangle.

a

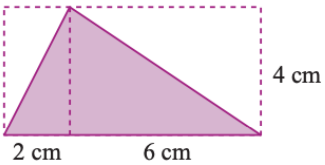

b

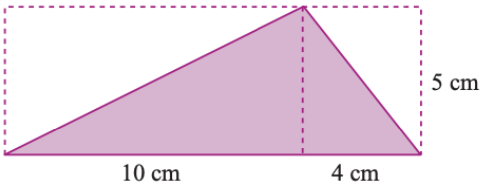

5 Find an expression for the area of each shaded triangle.

a

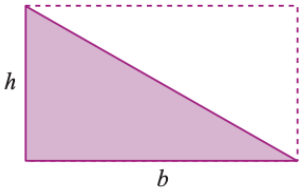

b

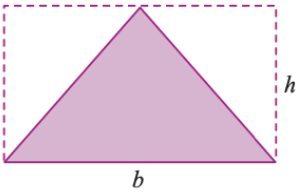

6 Copy and complete the following:
The area of a triangle with base b and perpendicular height h is $A = \frac{\square}{2}$.

In Investigation 2 you developed a rule for finding the area of a triangle.

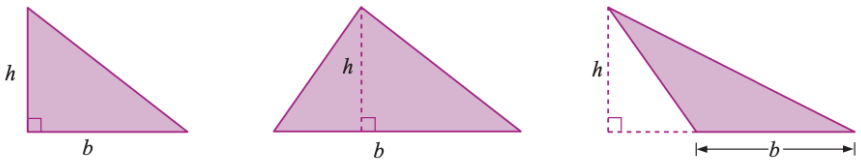

The area of a triangle is half the area of the rectangle enclosing it.

Area of triangle $= \frac{1}{2}(\text{base} \times \text{height})$

$$A = \frac{1}{2}bh \text{ or } A = \frac{bh}{2}$$

With obtuse-angled triangles, the perpendicular height is shown outside the triangle.

Find the areas of the following triangles.

a

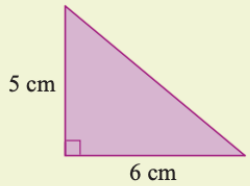

b

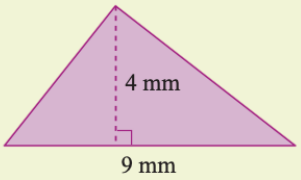

c

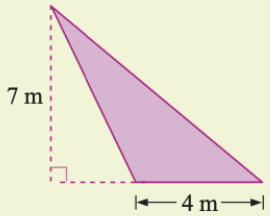

a $A = \frac{1}{2}bh$
$= \frac{1}{2} \times 6 \times 5$
$= 15 \text{ cm}^2$

b $A = \frac{1}{2}bh$
$= \frac{1}{2} \times 9 \times 4$
$= 18 \text{ mm}^2$

c $= \frac{1}{2}bh$
$= \frac{1}{2} \times 4 \times 7$
$= 14 \text{ m}^2$

View the video

1 Complete to find the areas of the following triangles.

a

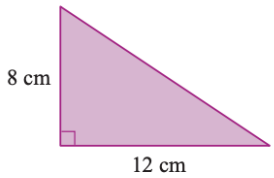

$A = \frac{1}{2}bh$
$= \frac{1}{2} \times$ ___ $\times 8$
$=$ ___ cm^2

b

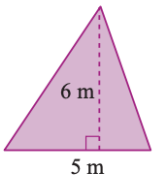

$A = \frac{1}{2}bh$
$= \frac{1}{2} \times 5 \times$ ___
$=$ ___ m^2

c

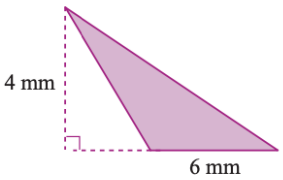

$A = \frac{1}{2}bh$
$= \frac{1}{2} \times$ ___ $\times$ ___
$=$ ___ mm^2

2 Find the areas of the following triangles.

a

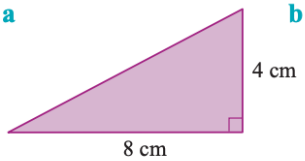

b

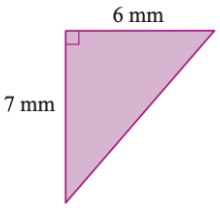

c

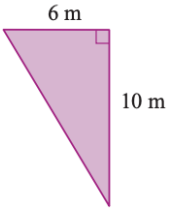

d

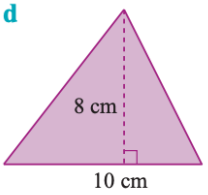

e

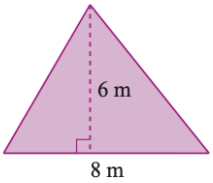

f

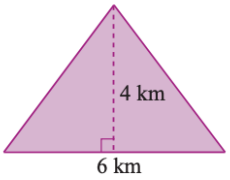

g

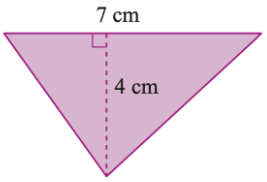

h

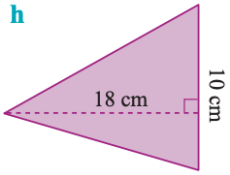

i

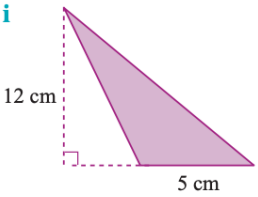

j

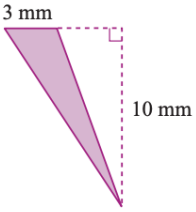

k

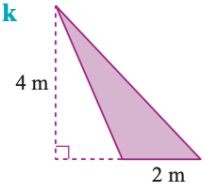

l

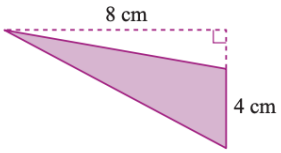

Find the areas of the following shapes.

a

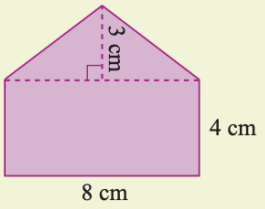

b

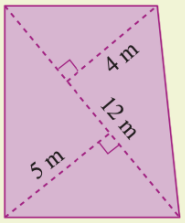

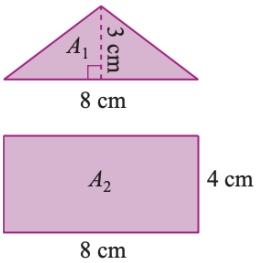

a This shape is made up of a rectangle and a triangle.

$A = A_1 + A_2$

$= \frac{1}{2}(8 \times 3) + (8 \times 4)$

$= 12 + 32$

$= 44 \text{ cm}^2$

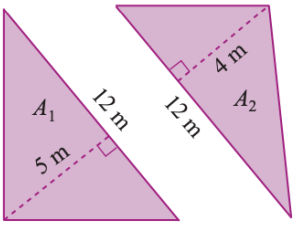

b This shape is made up of two triangles.

$A = A_1 + A_2$

$= \frac{1}{2}(12 \times 5) + \frac{1}{2}(12 \times 4)$

$= 30 + 24$

$= 54 \text{ m}^2$

3 Complete the following to find the area of these shapes.

a

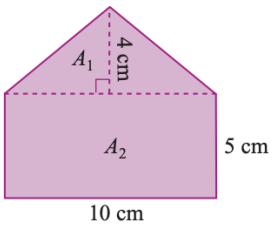

$A = A_1 + A_2$

$= \frac{1}{2}(\_\_\_ \times 4) + (10 \times \_\_\_)$

$= \_\_\_ + \_\_\_$

$= \_\_\_ \text{ cm}^2$

b

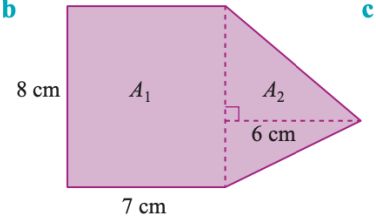

$A = A_1 + A_2$

$= (8 \times \_\_\_) + \frac{1}{2}(8 \times \_\_\_)$

$= \_\_\_ + \_\_\_$

$= \_\_\_ \text{ cm}^2$

c

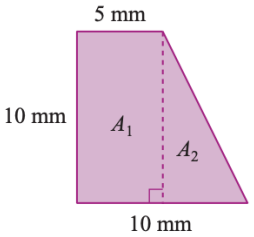

$A = A_1 + A_2$

$= (10 \times \_\_\_) + \frac{1}{2}(\_\_\_ \times \_\_\_)$

$= \_\_\_ + \_\_\_$

$= \_\_\_ \text{ mm}^2$

4 Find the areas of the following shapes.

a

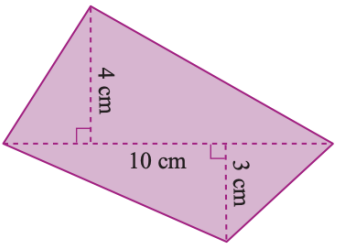

b

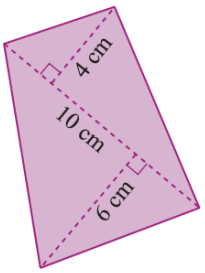

c

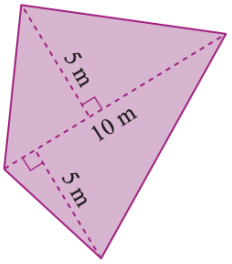

Check your answers

1 **a** $A = \frac{1}{2} \times 12 \times 8 = 48\ \text{cm}^2$

b $A = \frac{1}{2} \times 5 \times 6 = 15\ \text{m}^2$

c $A = \frac{1}{2} \times 6 \times 4 = 12\ \text{mm}^2$

2 **a** $16\ \text{cm}^2$ **b** $21\ \text{mm}^2$ **c** $30\ \text{m}^2$ **d** $40\ \text{cm}^2$
e $24\ \text{m}^2$ **f** $12\ \text{km}^2$ **g** $14\ \text{cm}^2$ **h** $90\ \text{cm}^2$
i $30\ \text{cm}^2$ **j** $15\ \text{m}^2$ **k** $4\ \text{mm}^2$ **l** $16\ \text{cm}^2$

3 **a** $A = \frac{1}{2}(10 \times 4) + (10 \times 5) = 20 + 50 = 70\ \text{cm}^2$

b $A = (8 \times 7) + \frac{1}{2}(8 \times 6) = 56 + 24 = 80\ \text{cm}^2$

c $A = (10 \times 5) + \frac{1}{2}(10 \times 5) = 50 + 25 = 75\ \text{mm}^2$

4 **a** $35\ \text{cm}^2$ **b** $50\ \text{cm}^2$ **c** $50\ \text{m}^2$