WALT: apply key Number skills to complete maths puzzles

Success Criteria: I know . . .

- The order of operations
- Place value
- Addition and subtraction

1 Complete these magic squares. Each row, column and main diagonal add up to the same magic total.

a

15		
	16	18
		17

b

		9
	12	14
		13

c

3	17		6
	8		11
		13	
15		4	18

2 Decide where brackets should go to make each statement true.

a $5 + 2 \times 3 = 21$

b $16 - 8 \div 10 - 6 = 2$

c $4 + 2 \times 7 - 1 \times 3 = 43$

3

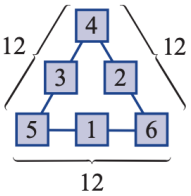

Each side on a magic triangle adds up to the same number, as shown in this example with a sum of 12 on each side.

a Place the digits 1 to 6 in a magic triangle with three digits along each side so that each side adds up to the given number.

i 9

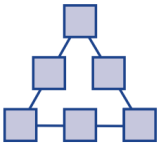

ii 10

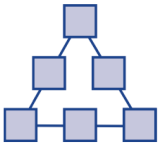

b Place the digits 1 to 9 in a magic triangle with four digits along each side so that each side adds up to the given number.

i 20

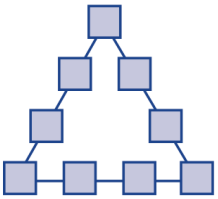

ii 23

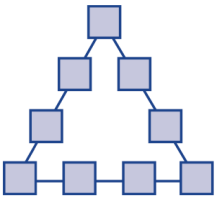

4 Sudoku is a popular logic number puzzle made up of a 9 by 9 square, where each column and row can use the digits 1, 2, 3, 4, 5, 6, 7, 8 and 9 only once. Also, each digit is to be used only once in each 3 by 3 square. Solve these puzzles.

	4				2		8	7
2	8		7		9		1	
			6			3		5
	3	7		2				8
	6	5	4	7	8			2
			2	6				
					7	5		
		8	3	9		2	7	

	7			6	9	3		
		4	1		8			7
8					2	9	1	
3		1						
	2	8	5		3			
	5	6		9		2		
	3	9			5			
6				8	4			
5			9		7			

5

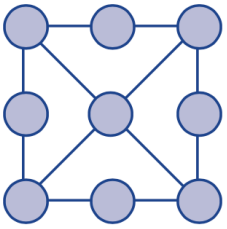

The sum along each line is 15. Can you place each of the digits 1, 2, 3, 4, 5, 6, 7, 8 and 9 to make this true?

6 Find all the missing digits in these products.

a

$$\begin{array}{r} \square\,1\,\square \\ \times \quad 7 \\ \hline \square\,5\,1\,\square \end{array}$$

b

$$\begin{array}{r} 2\,9\,\square \\ \times \quad 3 \\ \hline 8\,\square\,\square \end{array}$$

Multiple-choice questions

1 Which of the following is *not* true?

A $2 < 3$ **B** $12 \leq 9$ **C** $15 > 2$
D $13 \geq 13$ **E** $7 \neq 8$

2 The place value of 7 in 2713 is :

A 7 **B** 70 **C** 700
D 7000 **E** 100

3 Which of the following is *not* true?

A $2 + 3 = 3 + 2$ **B** $2 \times 3 = 3 \times 2$ **C** $(2 \times 3) \times 4 = 2 \times (3 \times 4)$
D $5 \div 2 \neq 2 \div 5$ **E** $7 - 2 = 2 - 7$

4 The sum of 198 and 103 is:

A 301 **B** 304 **C** 299
D 199 **E** 95

5 The difference between 126 and 29 is:

A 102 **B** 97 **C** 103
D 98 **E** 99

6 The product of 7 and 21 is:

A 147 **B** 141 **C** 21
D 140 **E** 207

7 The missing digit in this division is: $\begin{array}{r} \square\,3\;7 \\ 3\overline{)\;4\;{}^{1}1^{2}\,1} \end{array}$

A 2 **B** 0 **C** 4
D 1 **E** 3

8 The remainder when 317 is divided by 9 is:

A 7 **B** 5 **C** 2
D 1 **E** 0

9 458 rounded to the nearest 100 is:

A 400 **B** 500 **C** 460
D 450 **E** 1000

10 The answer to $4 \times 3 - 26 \div 13$ is:

A 10 **B** 25 **C** 6
D 12 **E** 14

Short-answer questions

1 Arrange these numbers from smallest to largest.

a 317, 713, 731, 371, 173, 137

b 1001, 1010, 199, 999, 1000, 1900, 1090

2 Write down the place value of the digit 5 in these numbers.

a 357 **b** 5249 **c** 356 612

3 Use a mental strategy to find these sums and differences.

a $124 + 335$ **b** $687 - 324$ **c** $59 + 36$ **d** $256 - 39$

4 Find these sums and differences.

a $\begin{array}{r} 76 \\ +52 \\ \hline \end{array}$ **b** $\begin{array}{r} 137 \\ +218 \\ \hline \end{array}$ **c** $\begin{array}{r} 329 \\ -138 \\ \hline \end{array}$ **d** $\begin{array}{r} 926 \\ -187 \\ \hline \end{array}$

5 Use a mental strategy to work out:

a 5×19 **b** 22×6 **c** 5×44

d $123 \div 3$ **e** $264 \div 8$ **f** $96 \div 4$

g 29×1000 **h** 36×300 **i** $14\,678 \div 1$

6 Show your working to find each answer.

a $\begin{array}{r} 39 \\ \times\ 4 \\ \hline \end{array}$ **b** $\begin{array}{r} 21 \\ \times 40 \\ \hline \end{array}$ **c** $\begin{array}{r} 157 \\ \times\ \ 9 \\ \hline \end{array}$ **d** $\begin{array}{r} 27 \\ \times 13 \\ \hline \end{array}$

e $3\overline{)135}$ **f** $9\overline{)912}$ **g** $7\overline{)327}$ **h** $4\overline{)30\,162}$

7 Find the missing digits in these problems.

a $\begin{array}{r} 2\,\square\,3 \\ +\,7\ 3\ \square \\ \hline 9\ 6\ 1 \end{array}$ **b** $\begin{array}{r} \square\,2\,\square \\ -\,4\ \square\ 3 \\ \hline 2\ 5\ 6 \end{array}$

c $\begin{array}{r} \square\,1 \\ \times\ \ \ 7 \\ \hline 2\,8\,\square \end{array}$ **d** $2\overline{)\square\,{}^{1}1^{1}\,\square}$ with no remainder

8 Round these numbers as indicated.

a 72 (nearest 10) **b** 3268 (nearest 100) **c** 951 (nearest 100)

9 Use *leading digit approximation* to estimate the answers to these problems.

a $289 + 532$ **b** 22×19 **c** 452×11 **d** $99 \div 11$

10 Use *order of operations* to find the answers to these problems.

a $3 \times (2 + 6)$ **b** $6 - 8 \div 4$ **c** $(7 - 4) \div 3$

d $20 \div 10 + 9 \times 10$ **e** $2 \times 8 - 12 \div 6$ **f** $40 \div (5 + 3) - 2$

g $(5 + 2) \times 3 - (8 - 7)$ **h** $0 \times (988\,234 \div 3)$ **i** $1 \times (3 + 2 \times 5)$

Extension

Extended-response questions

1

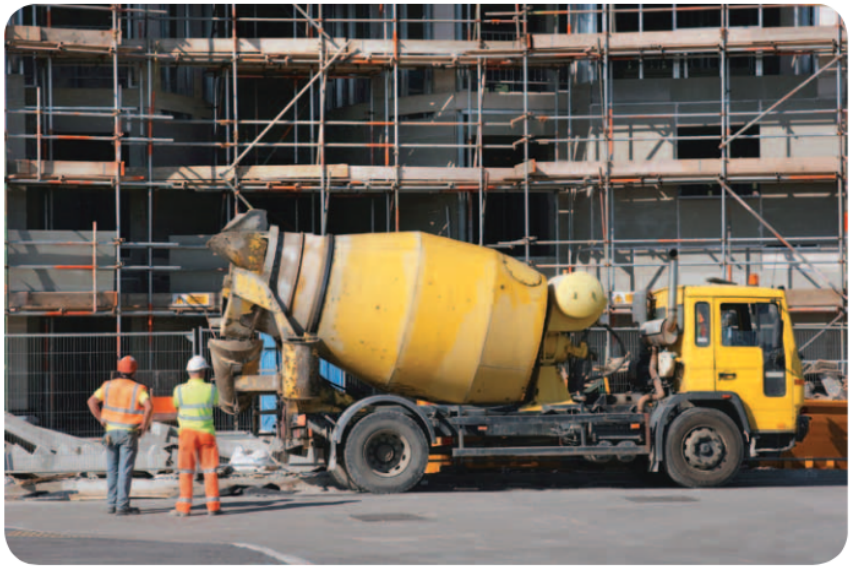

A city tower construction uses 450 tonnes of cement. The cement is trucked from a factory that is 2 kilometres from the construction site. Each cement mixer can carry 5 tonnes of cement. The cement costs $350 per truck load for the first 10 loads and $300 per load after that.

a How many loads of cement are needed?

b Find the total distance travelled by the cement mixers to deliver all loads. They need to return to the factory after each load.

c Find the total cost of cement needed to make concrete for the tower construction.

d If the price of concrete was always $350 regardless of the number of loads, how much more would it cost for the concrete?

2

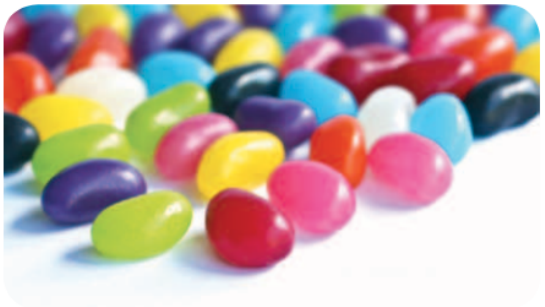

One night Ricky and her brother Micky decide to have some fun at their father's sweet shop. In the shop they collected 3 tins of 25 jelly beans, 4 packets of 32 choc buds, 5 boxes of 10 smarties and 12 packets of 5 liquorice sticks.

a Find the total number of sweets.

b Find the difference between the number of choc buds and the number of smarties.

c Ricky and Micky decide to divide each type of sweet into groups of 7 and then eat any remainder. Which type of sweet will they eat the most of and how many?

ANswers

Puzzles and games

1 a

15	20	13
14	16	18
19	12	17

b

11	16	9
10	12	14
15	8	13

c

3	17	16	6
14	8	9	11
10	12	13	7
15	5	4	18

2 a $(5 + 2) \times 3 = 21$

b $(16 - 8) \div (10 - 6) = 2$

c $4 + (2 \times 7 - 1) \times 3 = 43$

3 a i

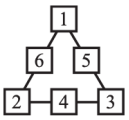

ii

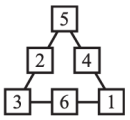

b i

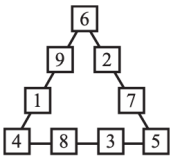

ii

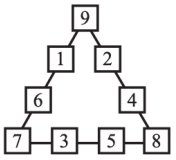

4

5	4	6	1	3	2	9	8	7
2	8	3	7	5	9	6	1	4
7	9	1	6	8	4	3	2	5
8	2	4	5	1	3	7	6	9
1	3	7	9	2	6	4	5	8
9	6	5	4	7	8	1	3	2
3	7	9	2	6	5	8	4	1
6	1	2	8	4	7	5	9	3
4	5	8	3	9	1	2	7	6

1	7	5	4	6	9	3	8	2
2	9	4	1	3	8	6	5	7
8	6	3	7	5	2	9	1	4
3	4	1	2	7	6	8	9	5
9	2	8	5	4	3	7	6	1
7	5	6	8	9	1	2	4	3
4	3	9	6	2	5	1	7	8
6	1	7	3	8	4	5	2	9
5	8	2	9	1	7	4	3	6

5

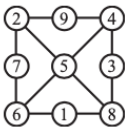

6 Answers may vary; e.g.

a
$$\begin{array}{r} \boxed{2}1\,\boxed{7} \\ \times \quad 7 \\ \hline \boxed{1}5\,1\,\boxed{9} \end{array}$$

b
$$\begin{array}{r} 2\,9\,\boxed{5} \\ \times \quad 3 \\ \hline 8\,\boxed{8}\,\boxed{5} \end{array}$$

Multiple-choice questions

1 B **2** C **3** E **4** A **5** B
6 A **7** D **8** C **9** B **10** A

Short-answer questions

1 a 137, 173, 317, 371, 713, 731
b 199, 999, 1000, 1001, 1010, 1090, 1900
2 a 50 **b** 5000 **c** 50 000
3 a 459 **b** 363 **c** 95 **d** 217
4 a 128 **b** 355 **c** 191 **d** 739