Name : _____

Classifying Triangles

Sheet 1

Tick the boxes that apply to each triangle.

Triangle	Equilateral	Isosceles	Scalene	Acute	Obtuse	Right
1) 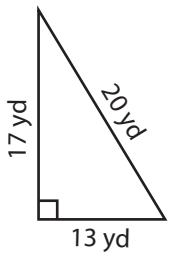						
2) 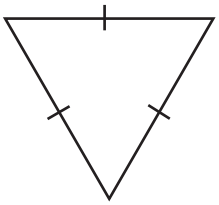						
3) 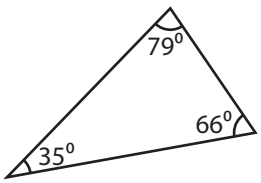						
4) 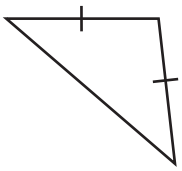						
5) 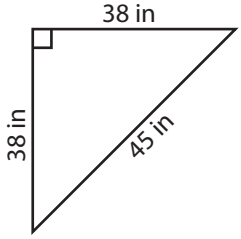						

Name : _____

Answer key

Classifying Triangles

Sheet 1

Tick the boxes that apply to each triangle.

Triangle	Equilateral	Isosceles	Scalene	Acute	Obtuse	Right
1) 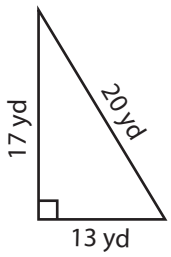			✓			✓
2) 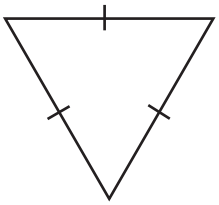	✓			✓		
3) 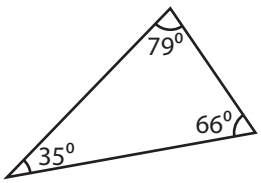			✓	✓		
4) 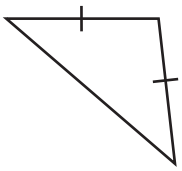		✓			✓	
5) 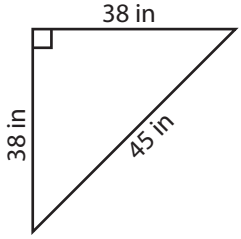		✓				✓