Acidic, basic, or neutral

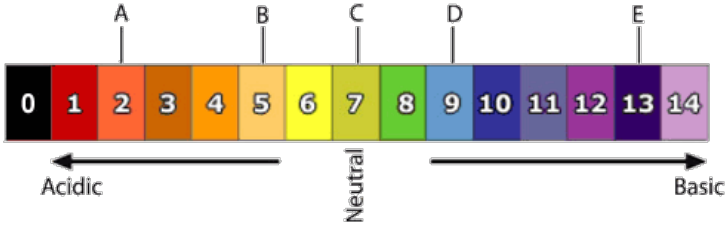

This task assesses your ability to use a pH scale.

The pH scale measures how acidic or basic a substance is.

Jane used universal indicator to find the pH of some common substances. Here are her results.

Put the substances she tested into the group where they belong.

- Battery acid pH 2
- Lemon juice pH 3
- Rain water pH 6.5
- Tea pH 5
- Distilled water pH 7
- Salt water pH 7
- Blood pH 7.5
- Dishwasher powder pH 11
- Oven cleaner pH 10
- Shampoo pH 8

Acidic	Neutral	Basic

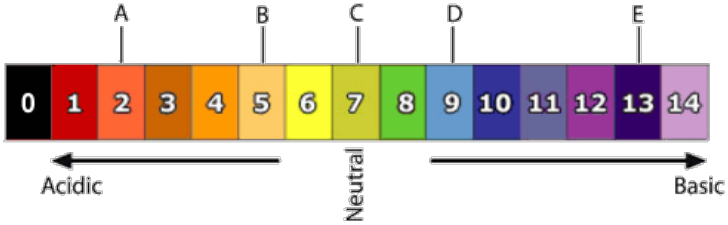

The arrows in the diagram of the pH scale show the direction of increasing strength for acids and bases.

Substances tested	pH
Tea	5
Dishwasher powder	11
Distilled water	7
Lemon juice	3
Battery acid	2
Oven cleaner	10
Salt water	7
Shampoo	8
Blood	7.5
Rainwater	6.5

From the substances shown which substance is the most **basic**?

Tea pH 5| Dishwasher powder pH 11| Distilled water pH 7| Lemon juice pH 3| Battery acid pH 2 | Oven cleaner pH 10| Salt water pH 7| Shampoo pH 8| Blood pH 7.5| Rainwater pH 6.5

From the substances shown which substance is the most **acidic**?

Tea pH 5| Dishwasher powder pH 11| Distilled water pH 7| Lemon juice pH 3| Battery acid pH 2 | Oven cleaner pH 10| Salt water pH 7| Shampoo pH 8| Blood pH 7.5| Rainwater pH 6.5

Published on *Assessment Resource Banks* (https://arbs.nzcer.org.nz)